Power Point Study– 08-1Alkene Nomenclature **Name:**

1) Name or write the structure of the following compounds:

		CH_3 Cl	H_3C Br Cl Br CH_3

2) Label the following alkenes as E or Z or neither.

HO Cl Cl Br

3) Label the following as having highest and lowest stability.

4) What is the degree of unsaturation (hydrogen deficiency index) of a compound of formula C_5H_8? Propose at least 4 structures for such a compound.

5) What is the degree of unsaturation in the compound below?